ESTUDIO DE ESCALAS, TRIADAS Y TONALIDAD RELATIVA

Según la tonalidad dada halle la tonalidad relativa, construya la escala, la triada y la armadura.

ESCALA	**I**	**II**	**III**	**IV**	**V**	**VI**	**VII**	**VIII**	**TRIADA**		
Mayor											
Menor											

ESCALA	**I**	**II**	**III**	**IV**	**V**	**VI**	**VII**	**VIII**	**TRIADA**		
Mayor											
Menor											

ESCALA	**I**	**II**	**III**	**IV**	**V**	**VI**	**VII**	**VIII**	**TRIADA**		
Mayor											
Menor											

ESCALA	**I**	**II**	**III**	**IV**	**V**	**VI**	**VII**	**VIII**	**TRIADA**		
Mayor											
Menor											

ESCALA	**I**	**II**	**III**	**IV**	**V**	**VI**	**VII**	**VIII**	**TRIADA**		
Mayor											
Menor											

ESCALA	**I**	**II**	**III**	**IV**	**V**	**VI**	**VII**	**VIII**	**TRIADA**		
Mayor											
Menor											

ESCALA	**I**	**II**	**III**	**IV**	**V**	**VI**	**VII**	**VIII**	**TRIADA**		
Mayor											
Menor											

ESCALA	**I**	**II**	**III**	**IV**	**V**	**VI**	**VII**	**VIII**	**TRIADA**		
Mayor											
Menor											

ESCALA	**I**	**II**	**III**	**IV**	**V**	**VI**	**VII**	**VIII**	**TRIADA**		
Mayor											
Menor											

ESCALA	**I**	**II**	**III**	**IV**	**V**	**VI**	**VII**	**VIII**	**TRIADA**		
Mayor											
Menor											

ESCALA	**I**	**II**	**III**	**IV**	**V**	**VI**	**VII**	**VIII**	**TRIADA**		
Mayor											
Menor											

ESCALA	**I**	**II**	**III**	**IV**	**V**	**VI**	**VII**	**VIII**	**TRIADA**		
Mayor											
Menor											